HONG KONG EXAMINATIONS AND ASSESSMENT AUTHORITY

HONG KONG DIPLOMA OF SECONDARY EDUCATION EXAMINATION

ECONOMICS PAPER 1

(SAMPLE PAPER)

Duration: 1 hour

INSTRUCTIONS

1. Read carefully the instructions on the Answer Sheet. Stick a barcode label and insert the information required in the spaces provided.

2. When told to open this book, you should check that all the questions are there. Look for the words '**END OF PAPER**' after the last question.

3. All questions carry equal marks.

4. **ANSWER ALL QUESTIONS**. You are advised to use an HB pencil to mark all the answers on the Answer Sheet so that wrong answers can be completely erased with a clean rubber.

5. You should mark only **ONE** answer for each question. If you mark more than one answer, you will receive **NO MARKS** for that question.

6. No marks will be deducted for wrong answers.

Not to be taken away before the end of the examination session

Provided by dse.life

There are 40 questions in this paper. Choose the **BEST** answer for each question.

1. The existence of scarcity implies that

   A. human wants are unlimited.
   B. all goods are economic goods.
   C. there is a cost in obtaining some goods.
   D. each and every economic good must have a market price.

2. Mary is choosing between two ways of spending her Christmas vacation: to work for her uncle and earn $3 000 or to join a cultural tour to Beijing.

   Which of the following will lower Mary's opportunity cost of working for her uncle?

   A. Mary's uncle reduces her wage to $2 000.
   B. The fee for the cultural tour decreases.
   C. An attractive section of the cultural tour is canceled.
   D. Mary's uncle agrees to employ her best friend to work with her.

3. A positive statement

   A. is always true.
   B. is refutable with facts.
   C. may contain a value judgment.
   D. may be the same as a normative statement if certain values are shared by many people.

4. Study the following information about Firm X and Firm Y.

	Firm X	Firm Y
Number of owners	2	50
Raising capital in the stock market	possible	not possible
Liability	limited	limited

According to the above information, Firm X is a _____ and Firm Y is a _____.

   A. public limited company … private limited company
   B. private limited company … partnership
   C. private limited company … public limited company
   D. public limited company … partnership

Provided by dse.life

5. Which of the following is an example of public good?

A. a study room provided by a charity organization
B. a public football court
C. a poem by Li Bai (李白)
D. an abandoned factory building

6. Which of the following would raise the average labour productivity?

A. an increase in the number of imported foreign specialists
B. an increase in the average working hours
C. a ban on the use of environmentally harmful machines
D. a cut in government subsidies for continuing education

7. A firm increases all its inputs to double its output. The following table shows the change in total cost after a change in output.

Total Output (Units)	Total Cost ($)
10 000	60 000
20 000	140 000

Based on the above information, we can conclude that

A. the firm enjoys economies of scale.
B. the firm suffers from diseconomies of scale.
C. the firm cannot cover its cost after doubling the output.
D. the optimal scale of production is 10 000 units of output.

8. The marginal cost schedule of a firm can be interpreted as its supply schedule in the production of a good because

A. marginal cost will increase when the output of the firm increases.
B. we can tell the quantity of the good the firm plans to produce from the marginal cost schedule given the price of the good.
C. the quantity of the good the firm plans to produce depends positively on the marginal cost of producing the good.
D. we can tell the price of the good from the marginal cost schedule given the quantity of the good.

Provided by dse.life

9. Suppose a Chinese computer manufacturer takes over a US computer manufacturer. Which of the following is **NOT** an advantage to the Chinese computer manufacturer in the above takeover?

A. turning a competitor into a partner
B. diversifying risk of demand fluctuation
C. building up the goodwill of the company
D. lowering the average cost of production

10. Peter Pang is an indigenous male resident in the New Territories. Which of the following are guided by price signals?

(1) He buys a concessionary house (丁屋) from his cousin.
(2) He is given a red packet by the Indigenous Inhabitant Representative (原居民代表) during the Lunar New Year.
(3) He rents one of his concessionary houses to a tenant who is not an indigenous resident.

A. (1) and (2) only
B. (1) and (3) only
C. (2) and (3) only
D. (1), (2) and (3)

11. Suppose the European Union imposes an import surcharge on China-made leather shoes exported to its member countries. In the member countries of the European Union,

A. the price of these goods will rise.
B. the price of these goods will fall.
C. the total expenditure on these goods will rise.
D. the total expenditure on these goods will fall.

Provided by dse.life

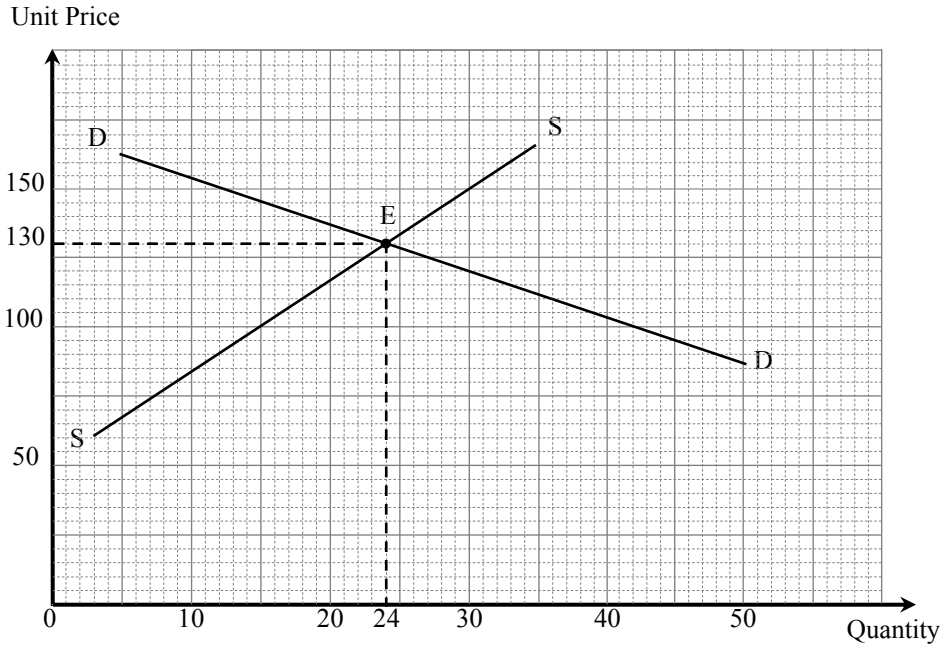

Answer Questions 12 and 13 by referring to the following information:

The graph below shows the market situation of Good X when the government provides a per-unit subsidy of $30 to the producers.

12. Suppose the government abolishes the above per-unit subsidy. The new market price would be _____.

A. $100
B. $120
C. $140
D. $160

13. Within the range of the original and new market prices, the elasticity of supply of Good X is

A. smaller than its elasticity of demand.
B. equal to its elasticity of demand.
C. greater than its elasticity of demand.
D. unity.

Provided by dse.life

14. During winter, women tend to buy more hydrating facial cream. As a result, the price of bottled hydrating facial cream of a particular brand changed by 20% and its quantity transacted rose from 2 000 bottles to 2 800 bottles per month.

We can conclude that within the above price range this bottled hydrating facial cream had

A. an elastic demand.
B. an inelastic demand.
C. an elastic supply.
D. an inelastic supply.

15.

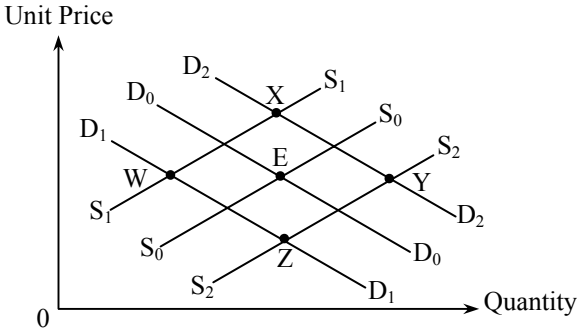

The following diagram shows the hotel accommodation market in London. Point E is the original equilibrium point.

Suppose there is a bomb attack in a tube (subway) station and there is a rise in the operating cost of hotels in London. The new equilibrium point in the diagram would be _____.

A. W
B. X
C. Y
D. Z

16. In order to reduce the number of plastic bags used, the government plans to impose a charge on consumers according to the number of plastic bags that consumers obtain from shops.

Which of the following concepts can be used to explain the above policy?

A. the law of demand
B. the principle of comparative advantage
C. diseconomies of scale
D. the law of diminishing marginal returns

Provided by dse.life

17. A market can be regarded as an oligopoly when

A. market information is not perfect.
B. the market is dominated by a few sellers.
C. the government restricts the entry of sellers into the market.
D. different sellers sell similar but differentiated products.

18. In which of the following situations will there be **NO** divergence between private and social costs / benefits?

A. A chemical factory upstream pollutes a river without considering the damage inflicted upon fish farmers downstream.
B. A diner smokes in a restaurant without considering the effects on people nearby.
C. A farmer raises some sheep which damage the crops of nearby farmland owned by the farmer.
D. A pianist plays the piano at home and receives no payment from his neighbour who enjoys the music.

19. Study the following Lorenz curves of two economies.

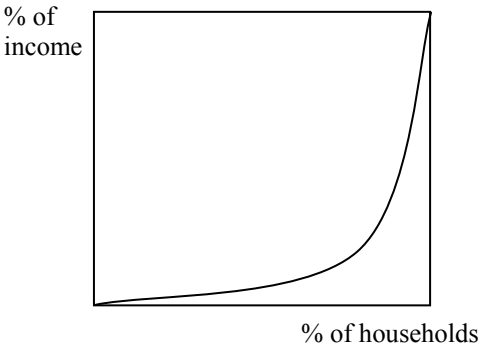

Lorenz curve of Country A

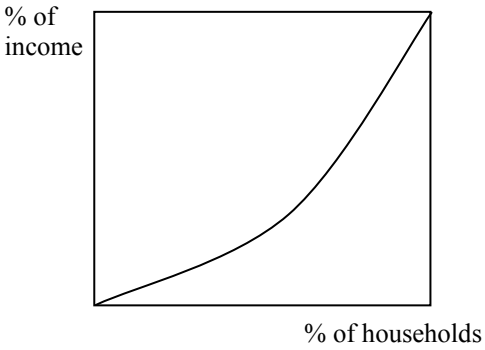

Lorenz curve of Country B

From the above diagrams, we can conclude that

A. the income distribution of Country A is more even than that of Country B.
B. the income distribution of Country B is more even than that of Country A.
C. the high-income group in Country A earns a higher income than that in Country B.
D. the high-income group in Country B earns a higher income than that in Country A.

Provided by dse.life

20. Suppose the government provides a per-unit subsidy to the producers of a good. This would lead to

A. an increase in consumer surplus and a fall in producer surplus, so having an ambiguous effect on efficiency.
B. an increase in producer surplus and a fall in consumer surplus, so having an ambiguous effect on efficiency.
C. an improvement in efficiency because both sellers and buyers would benefit from the subsidy.
D. a deadweight loss because the amount of subsidy provided by the government is greater than the sum of the increase in consumer and producer surpluses.

21. Study the following information of two economies.

	Per capita Gross Domestic Product (GDP)	Population	Gini Coefficient
Country A	US$10 000	20 million	0.45
Country B	US$12 000	10 million	0.3

Based on the above information, we can conclude that

A. the GDP of Country A is higher than that of Country B.
B. the income distribution of Country A is more even than that of Country B.
C. the general living standard of the low-income group in Country A is higher than that in Country B.
D. all of the above are correct.

22. Consider the following information about an economy:

	Growth rate (relative to previous year) (%)	
	Year 1	Year 2
Nominal GDP	–3	0
Real GDP	2	1
Population	2	–1

Which of the following about the economy is true?

A. The real output decreased in year 2.
B. The per capita nominal GDP decreased in year 2.
C. The nominal GDP in the above two years is the same.
D. The general price level decreased in year 1 but increased in year 2.

Provided by dse.life

23. Suppose the unemployed population of an economy is 300 000 while the unemployment rate is 6%. The employed population is _____.

A. 1 800 000
B. 2 100 000
C. 4 700 000
D. 5 000 000

24.

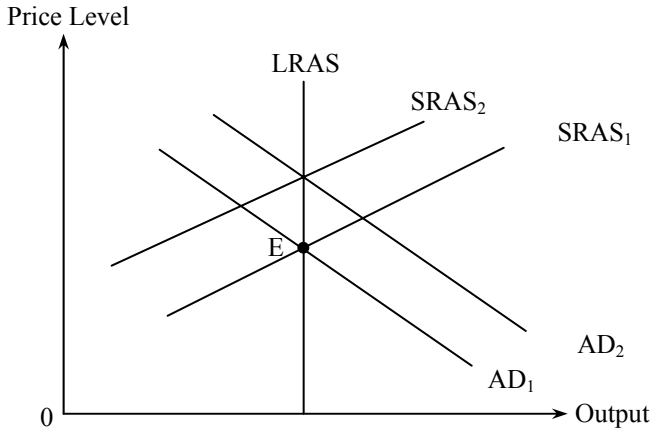

The diagram below shows the aggregate demand (AD) curves, the short run aggregate supply (SRAS) curves and the long run aggregate supply (LRAS) curve of an economy.

In the above diagram, point E is the initial equilibrium point. Which of the following are correct in the long run?

(1) If AD_1 shifts to AD_2, $SRAS_1$ will shift to $SRAS_2$.
(2) If AD_1 shifts to AD_2, AD_2 will shift back to AD_1.
(3) If $SRAS_1$ shifts to $SRAS_2$, AD_1 will shift to AD_2.
(4) If $SRAS_1$ shifts to $SRAS_2$, $SRAS_2$ will shift back to $SRAS_1$.

A. (1) and (3) only
B. (1) and (4) only
C. (2) and (3) only
D. (2) and (4) only

25. The short run aggregate supply curve will shift to the left if

A. the labour cost decreases.
B. the labour productivity increases.
C. the general price level increases.
D. the general price level is expected to increase.

Provided by dse.life

26. With an upward sloping short-run aggregate supply curve, an increase in the desire to import will lead to _____ in real national income and _____ in the price level.

A. an increase … an increase
B. an increase … a decrease
C. a decrease … a decrease
D. a decrease … an increase

27. Which of the following statements about money is / are correct?

A. Deflation reduces the purchasing power of money.
B. Money does not exist in a cashless society where all transactions are settled through an electronic payment system.
C. With the use of money in exchange, exchange is possible even when trading parties do not have double coincidence of wants.
D. All of the above are correct.

28. If the nominal interest rate on a one-year bond is 10% and the expected inflation rate is 2%, the nominal rate of return and the expected cost of holding cash are _____ and _____ respectively.

A. 0% … 8%
B. 0% … 10%
C. −2% … 8%
D. −10% … 10%

29. Mr Chan withdraws HK$4 000 000 from his deposit account in a restricted licence bank in Hong Kong. He then puts HK$3 500 000 as time deposit in a licensed bank in Hong Kong and holds the remaining HK$500 000 as cash.

The immediate effect of the above actions on the Hong Kong dollar money supply would be:

A. Both M2 and M3 remain unchanged.
B. M1 increases while M2 remains unchanged.
C. M2 increases while M3 remains unchanged.
D. M2 increases while M3 decreases.

Provided by dse.life

30. Which of the following may cause an increase in money supply?

(1) The central bank raises the discount rate.
(2) The central bank lowers the required reserve ratio.
(3) The central bank purchases government bonds from a commercial bank.

A. (1) and (2) only
B. (1) and (3) only
C. (2) and (3) only
D. (1), (2) and (3)

31. The table below shows the balance sheet of a banking system. Suppose the public holds $500 cash and the amount of its excess reserves is $600.

Assets ($)		Liabilities ($)	
Reserves	1 000	Deposits	2 000
Loans	1 000		

Which of the following statements about the banking system is correct ?

A. The required reserve ratio is 40%.
B. The maximum amount of deposits is $4 000.
C. The maximum banking multiplier is 5.
D. The monetary base is $2 500.

32. The classical quantity theory of money

(1) predicts that changes in money supply may have no effect on the general price level.
(2) predicts that changes in nominal national income are positively related to changes in money supply.
(3) assumes that the velocity of circulation of money is constant.

A. (1) and (2) only
B. (1) and (3) only
C. (2) and (3) only
D. (1), (2) and (3)

33. In the long run, a change in money supply will **NOT** affect

A. the price level.
B. the real output.
C. the nominal demand for money.
D. all of the above.

Provided by dse.life

34.

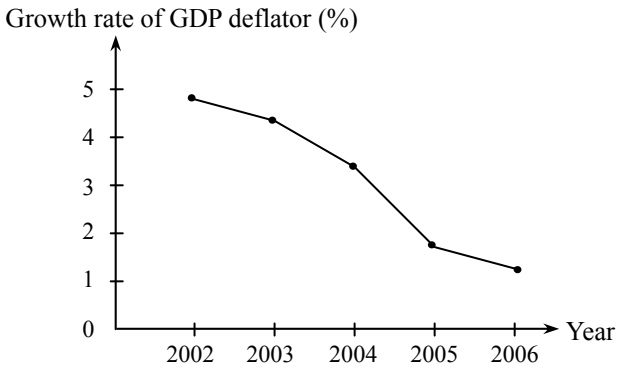

The above diagram shows that during the period

A. there is deflation in the economy.
B. the growth rate of money stock is negative.
C. the general price level is rising.
D. the standard of living is rising.

35. During unemployment, an increase in money supply will **NOT** raise

A. the real national income.
B. the nominal national income.
C. the price level.
D. the potential income.

36. Which of the following can help to solve an inflationary gap?

A. an increase in taxes
B. an increase in budget deficit
C. an increase in transfer payments
D. an increase in government expenditure

37. If Country X is more productive in producing every good than Country Y,

A. the gain from trade of Country X will be greater than that of Country Y.
B. mutually beneficial trade between the two countries is still possible.
C. Country Y will import every good from Country X instead of producing these goods by itself.
D. Country X may have a lower opportunity cost in producing every good than Country Y.

Provided by dse.life

38. If a country is running a current account deficit,

A. it must also be running a trade deficit.
B. its capital and financial account must be in surplus.
C. the foreign exchange reserves of the country must decrease.
D. all of the above are correct.

39.

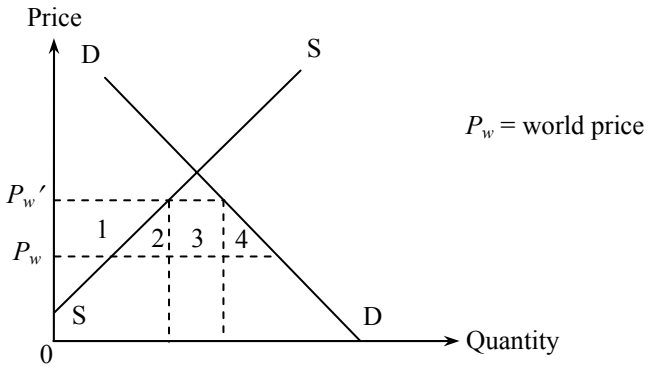

Suppose a country imposes a tariff on an import. The diagram below shows the country's supply of and demand for the good.

If the domestic price of the good increases from P_w to P_w' as a result of the tariff,

A. the total deadweight loss is equal to area 4.
B. the total loss in consumer surplus is equal to the sum of areas 2, 3 and 4.
C. the increase in producer surplus is equal to area 1.
D. the effect on consumer and producer surpluses is **uncertain**.

40.

Year X	Exchange rate
April	€ 1 = US$1.12
July	€ 1 = US$1.35

Under the linked exchange rate system, the above change in the exchange rate between the Euro and the US dollar will lead to

A. a decrease in the number of Europeans visiting Hong Kong.
B. a decrease in the number of Hong Kong people visiting the US.
C. an increase in the quantity of European cars exported to Hong Kong.
D. an increase in the quantity of Hong Kong garments exported to Europe.

END OF PAPER

Provided by dse.life